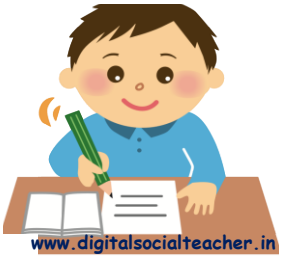

The World Between Wars
1900-1950 Part II

CHAPTER 14

WORK SHEET-1 **Question & Answers**

Answer the following questions.

½ Mark Questions

1. Consider the following statements.
   i. The main result of March revolution was non aristocratic Russians made a provisional government.
   ii. Russian Tsar last his power after March revolution.
   A. (i) Only B. (ii) only C. Both (i) and (ii) D. None of the these
2. Find out the odd one related to great depression.
   Germany, America, Britain, Russia.
3. Based on the relationship between the information in the first pair, complete the second pair.
   The Bloody Sunday : Russia :: Weimar Republic : ?
4. When was Soviet troops liberate Auschwitz during Second World War?
5. Who introduced the New Deal?
6. Based on the relationship between the information in the first pair, complete the second pair.
   New Deal : America :: Collective land forms : ?
7. Based on the relationship between the information in the first pair, complete the second pair.
   Peace and Bread : Russia :: Willing to do any work : ?
8. "Moscow appears much less clean than other European cities". Who said these words?
9. What was the secret state police of Germany?
10. Arrange the following Cities based on its location from East to West.
    Moscow, Newark, St Petersburg, Landon.
11. "More metal more weapons" poster released from which country?

1 Mark Questions

12. Expand GDR.
13. Define Communism?
14. What is Indoctrination?
15. Define Welfare state.
16. Who were participated in Yalta Conference?
17.

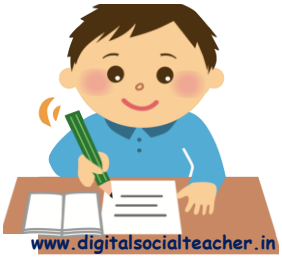

Expand 3Rs.

The World Between Wars
1900-1950 Part II

CHAPTER 14

WORK SHEET-2 **Question & Answers**

Answer the following questions.

2 Mark Questions

1. Write the differences between Julian calendar and Gregorian calendar?
2. Write the results of Great depression.

1 Mark Questions

3. Russian revolution brought in many changes in their society. What were they? And what challenges did they face?
4. What challenges were faced by Germany during Great depression and how did Nazi rulers and Hitler make use of it?

www.digitalsocialteacher.in

The World Between Wars
1900-1950 Part II

CHAPTER 14

WORK SHEET-3 **Map Pointing**

1.

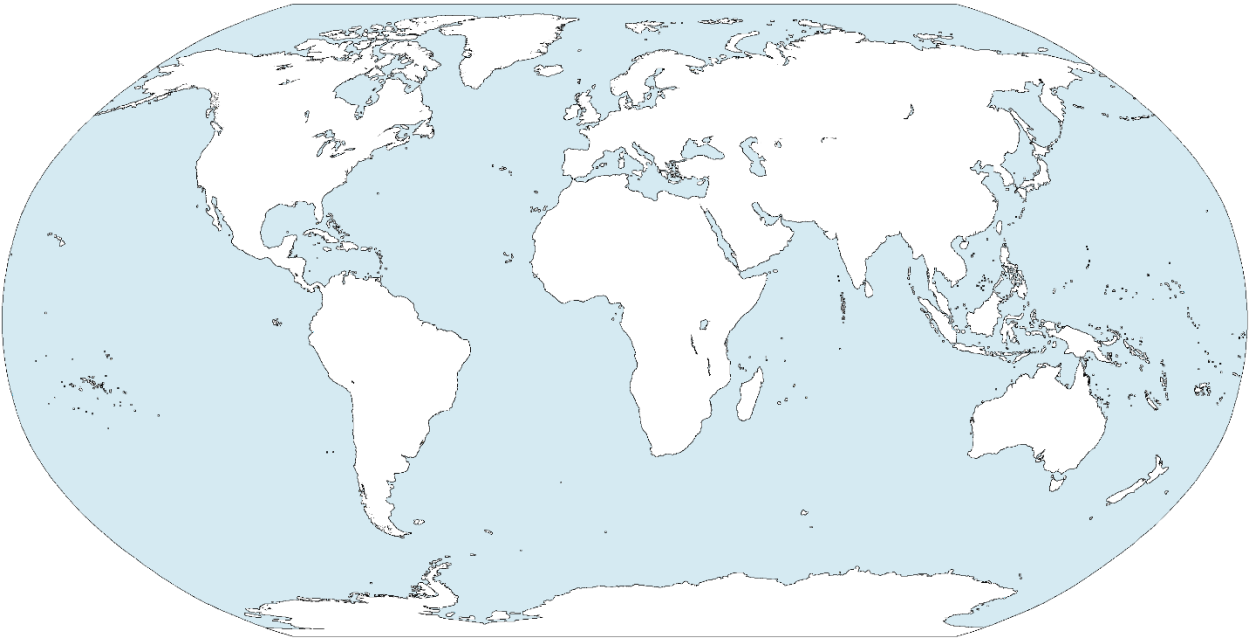

Point out the following points in India map.

1. Capital city of Russia (Masco)
2. The city where march revolution took place (St Petersburg)
3. The country where October revolution occurred (Russia)
4. Germany
5. America
6. Britain
7. Newyark
8. Japan
9. Stalin grad
10. Newrembarg
11. Poland

www.digitalsocialteacher.in

The World Between Wars
1900-1950 Part II

CHAPTER 14

WORK SHEET-3 **Map Reading**

2.

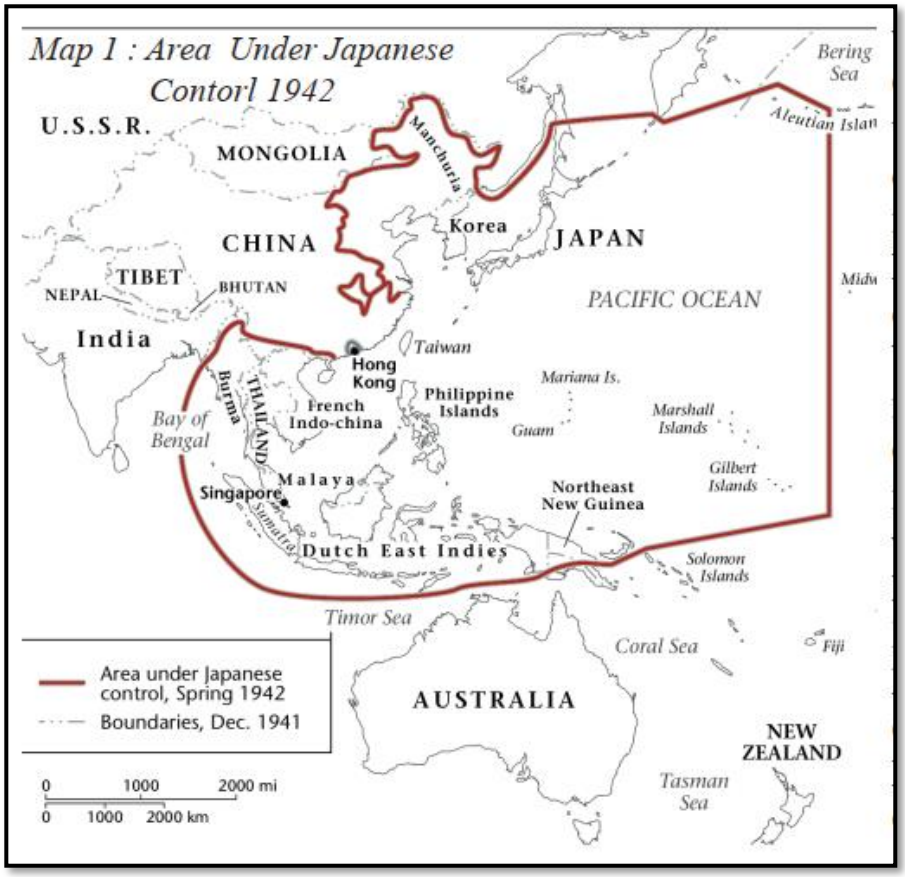

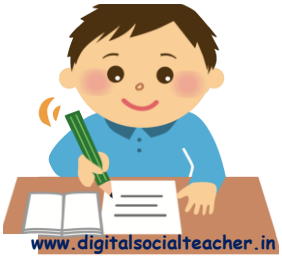

Read the following Europe map and answer the below questions.

a) Name any countries which were not under control of Japan?

b) Name any countries which were under control of Japan?

The World Between Wars
1900-1950 Part II

CHAPTER 14

WORK SHEET-4 **Information Skill**

3.

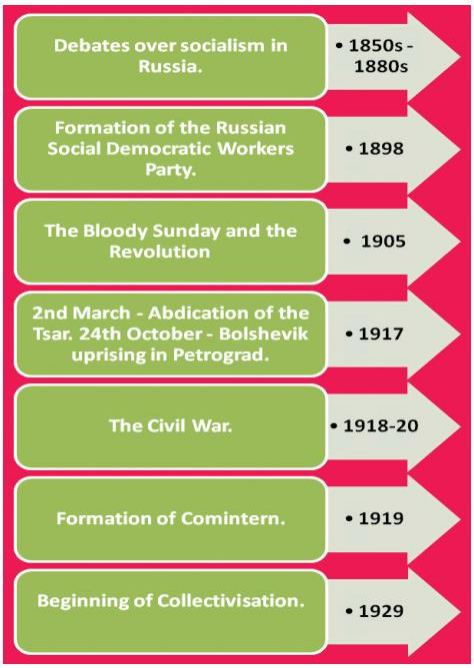

Read the following Time line chart and answer the below questions.

a) The Bloody Sunday took place in which country?

b) When was of the Russian social Democratic workers party formed?

c) Comintern formed in Which Year?

d) The civil war period?

4.

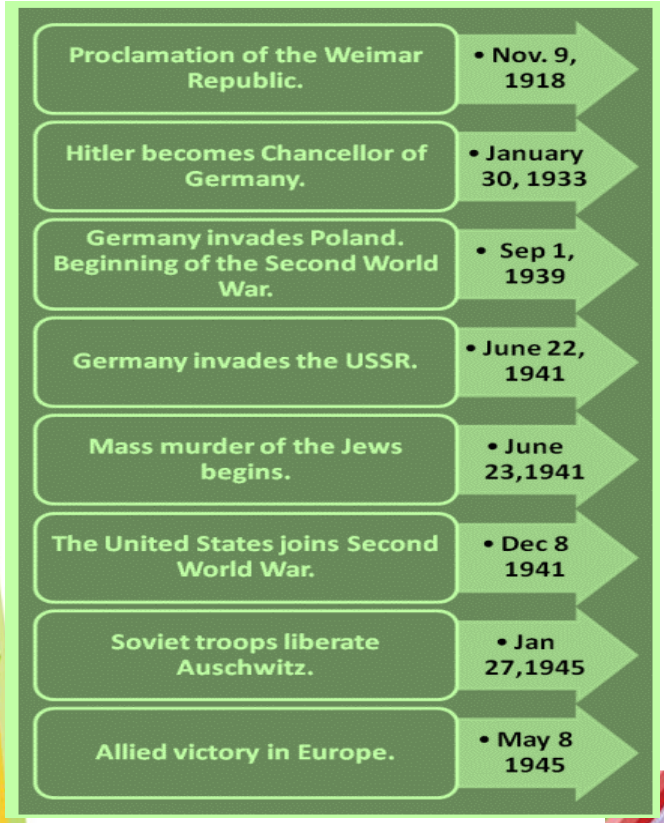

Read the following Time line chart and below questions.

a) Weimar Republic established in which Country?

b) Write any two incidents which are Held in 1941?

c) Finally which group got victory in World War II?

d) What is the immediate cause for World War II?

www.digitalsocialteacher.in

The World Between Wars
1900-1950 Part II

CHAPTER 14

WORK SHEET-4 **Information Skill**

6.

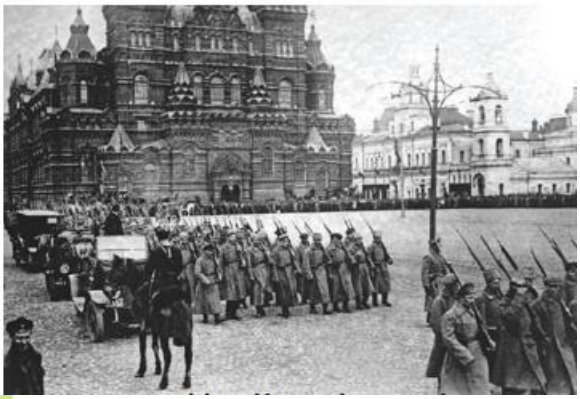

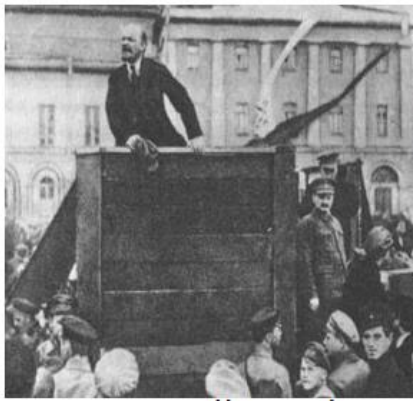

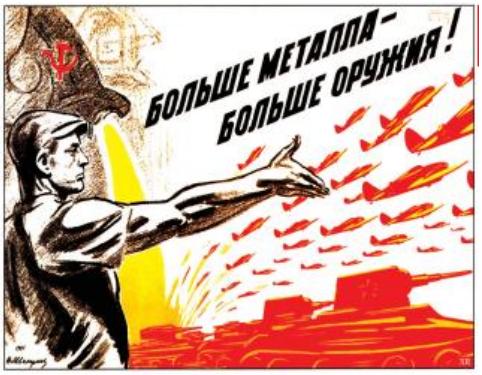

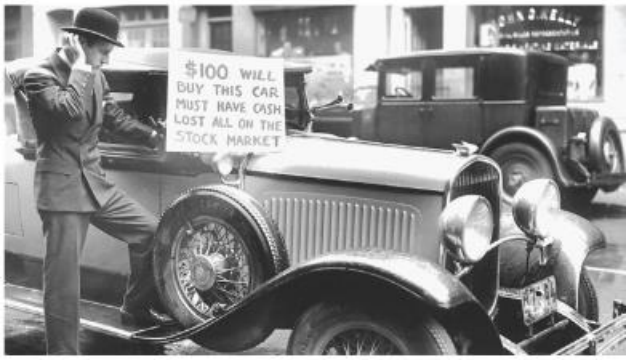

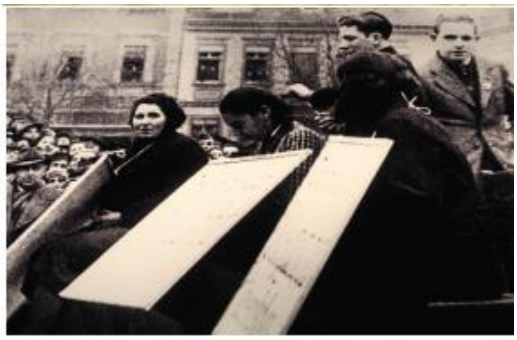

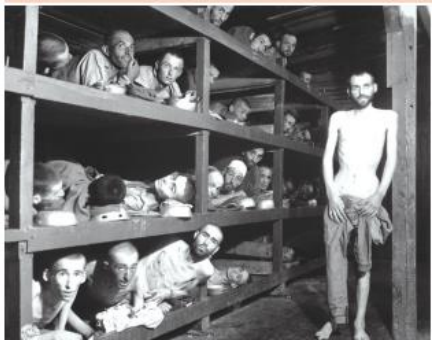

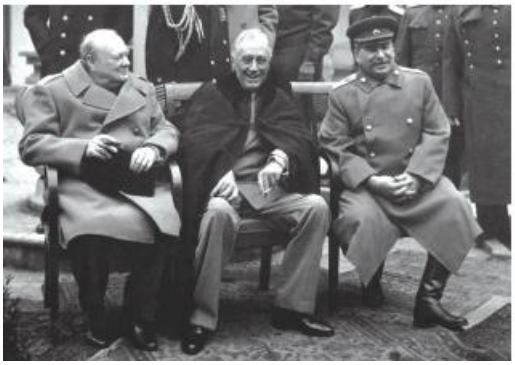

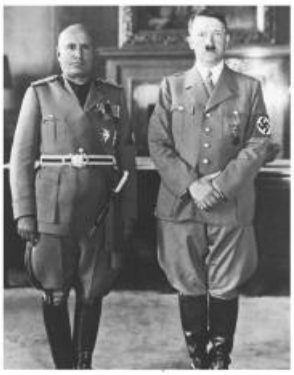

Write a sentence about every picture.

www.digitalsocialteacher.in

The World Between Wars
1900-1950 Part II

CHAPTER 14

WORK SHEET-4 **Information Skill**

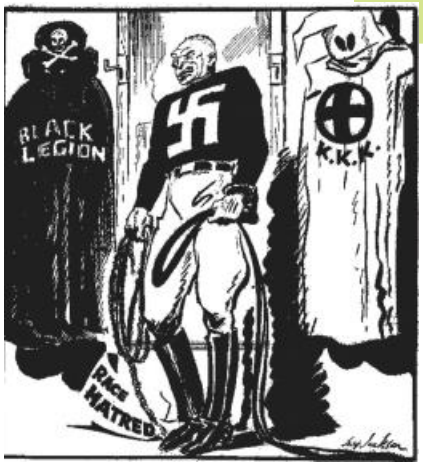

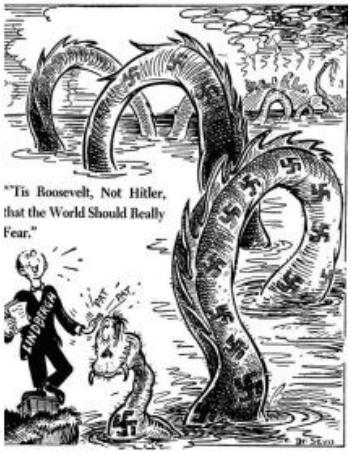

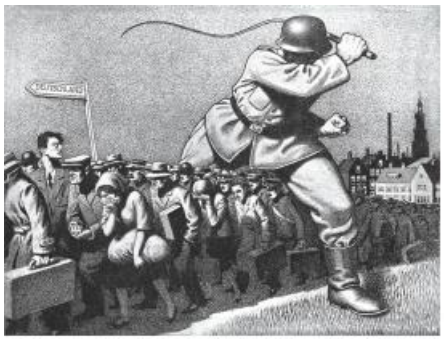

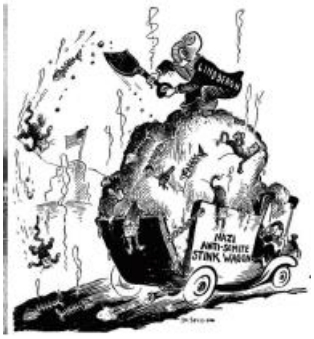

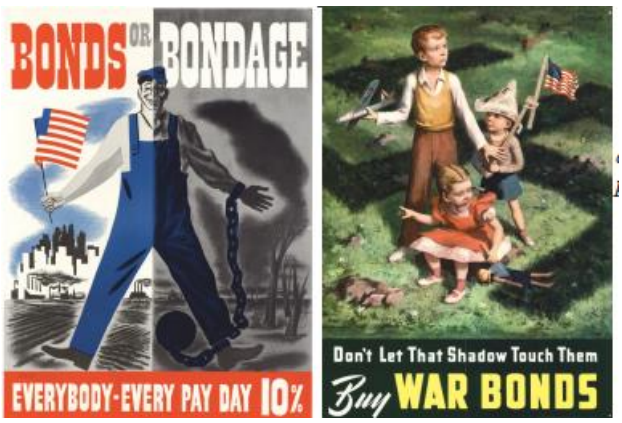